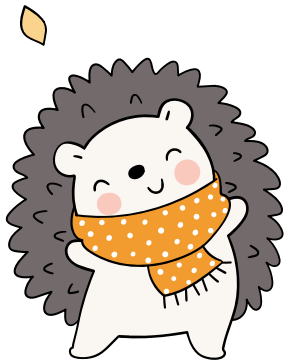



Nom .....

Prénom .....

cycle 2

# Livret d'activités de novembre

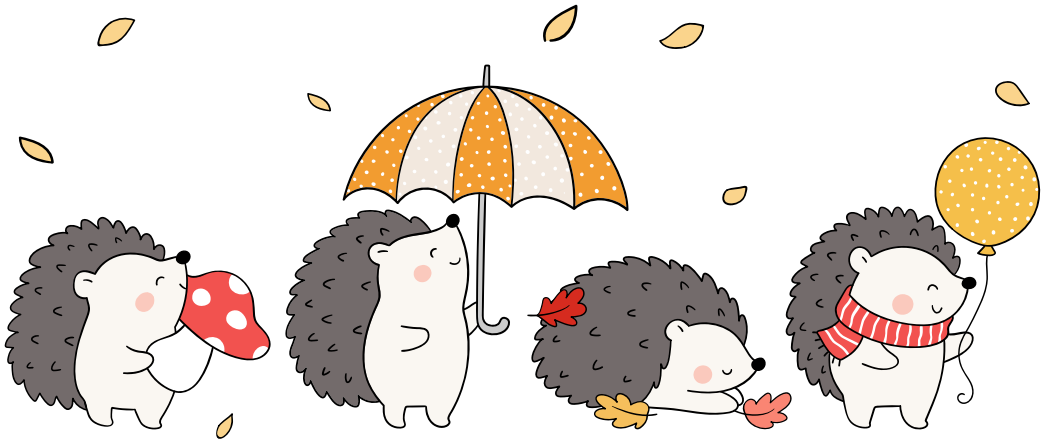

# Écris les mots sous les images.

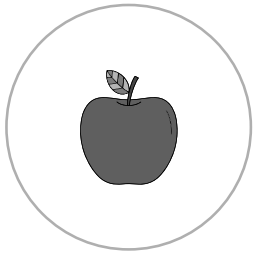

.....

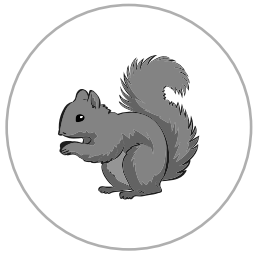

.....

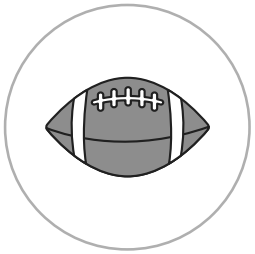

.....

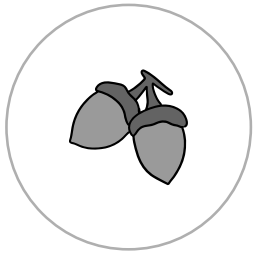

.....

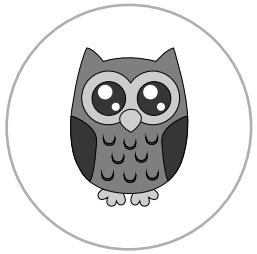

.....

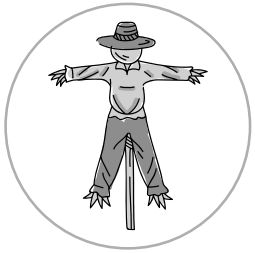

.....

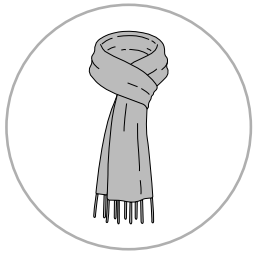

.....

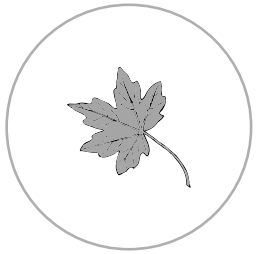

.....

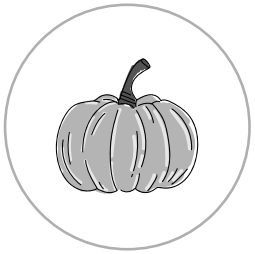

.....



# Complète l'image.

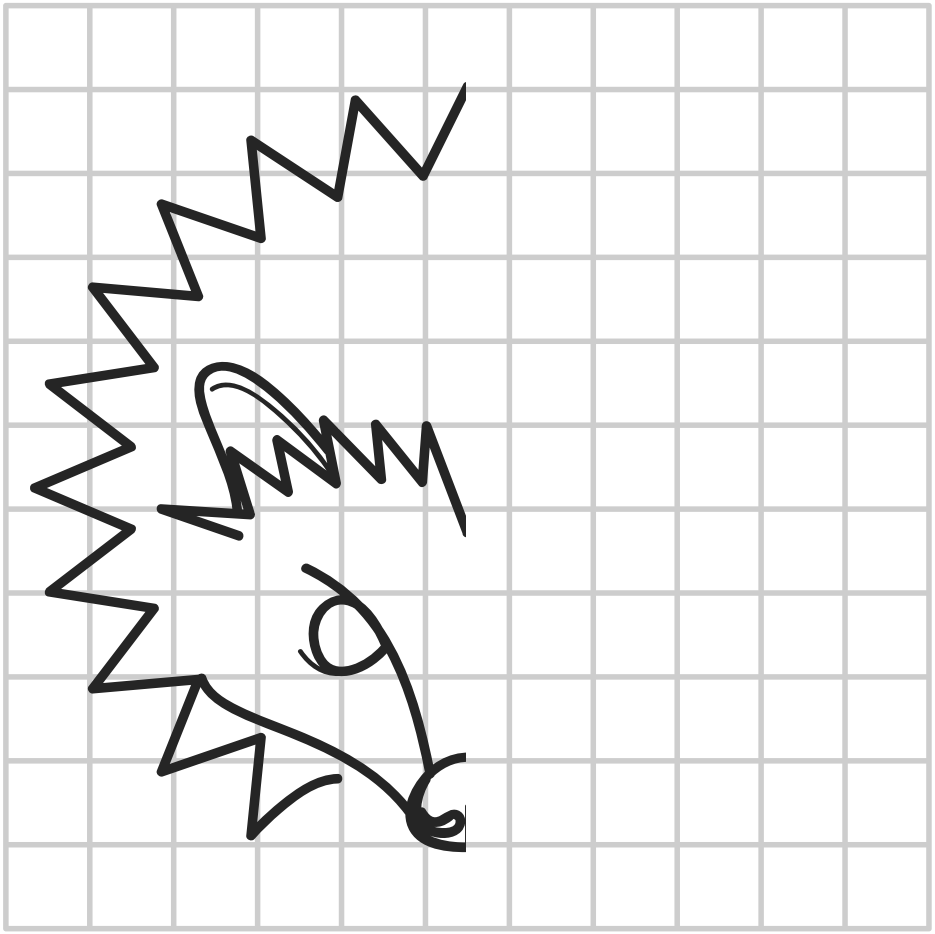

# Coche le bon mot.

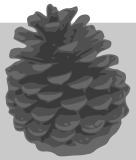

écureuil ☐
pomme de pin ☐
gland ☐

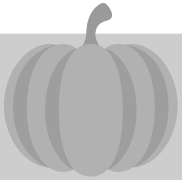

citrouille ☐
feuille ☐
hérisson ☐

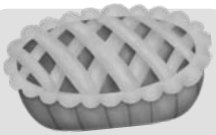

feuille ☐
champignon ☐
tarte ☐

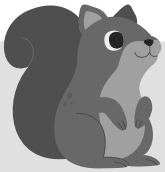

écureuil ☐
hérisson ☐
arbre ☐

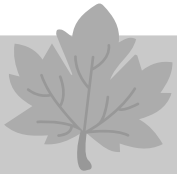

pull ☐
feuille ☐
pomme de pin ☐

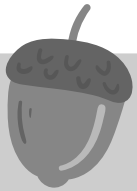

gland ☐
arbre ☐
citrouille ☐

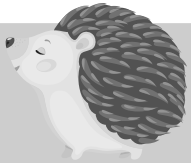

tarte ☐
hérisson ☐
champignon ☐

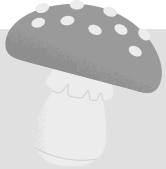

citrouille ☐
champignon ☐
pomme de pin ☐

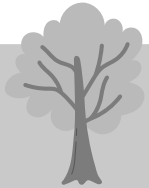

pull ☐
tarte ☐
arbre ☐



# Écris le nom des animaux-citrouille.

ours / hérisson / tigre / panda / rhinocéros
chat / pingouin / chèvre / cochon

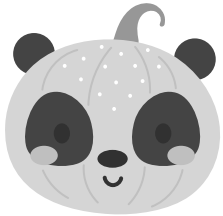

.....

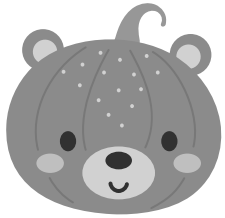

.....

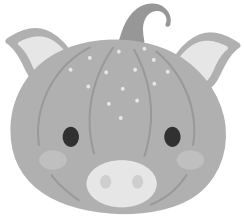

.....

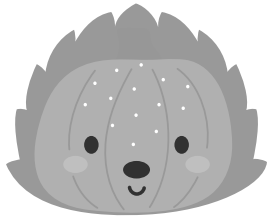

.....

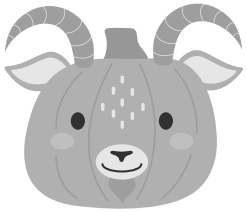

.....

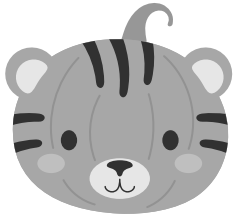

.....

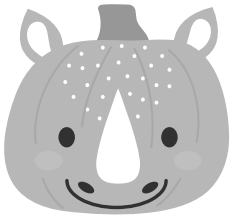

.....

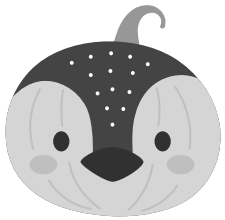

.....

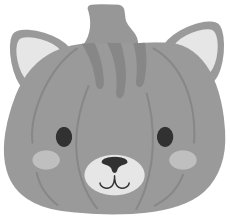

.....

# Colorie de la même couleur les animaux qui vont ensemble.

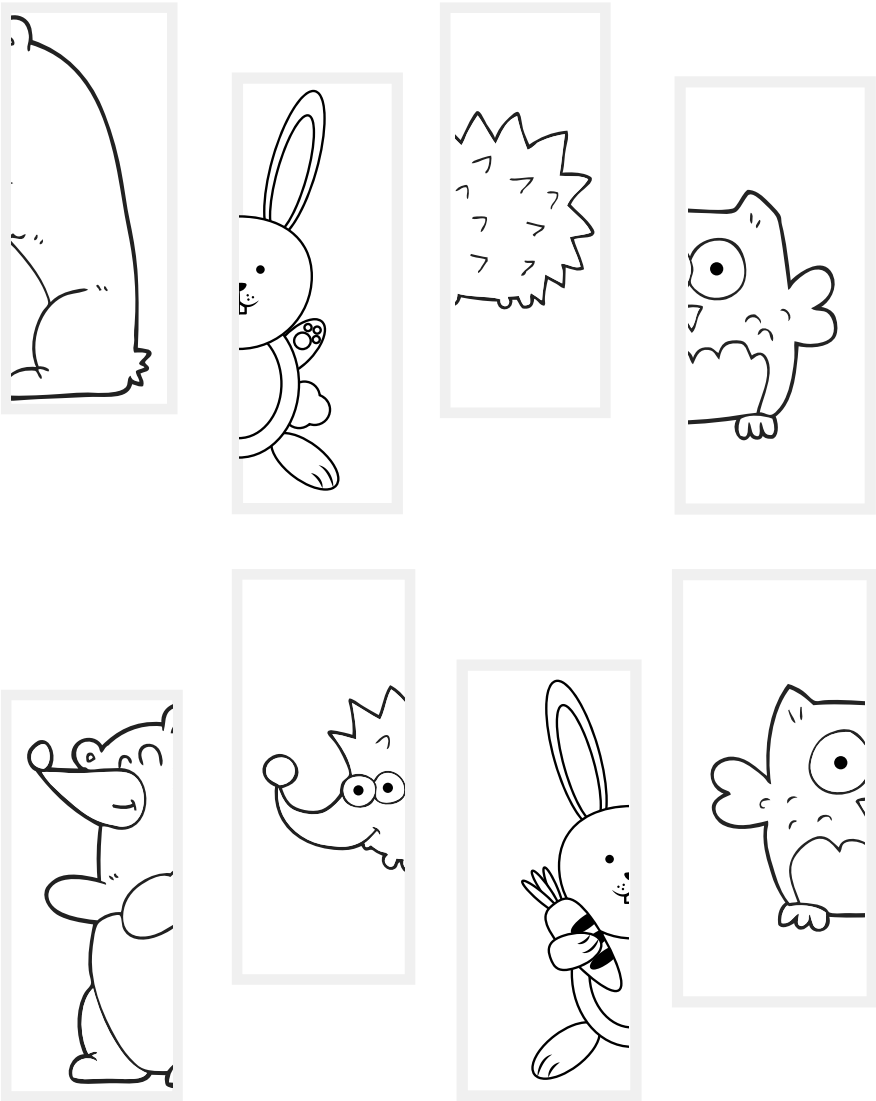



# Trie les verbes, noms et adjectifs.

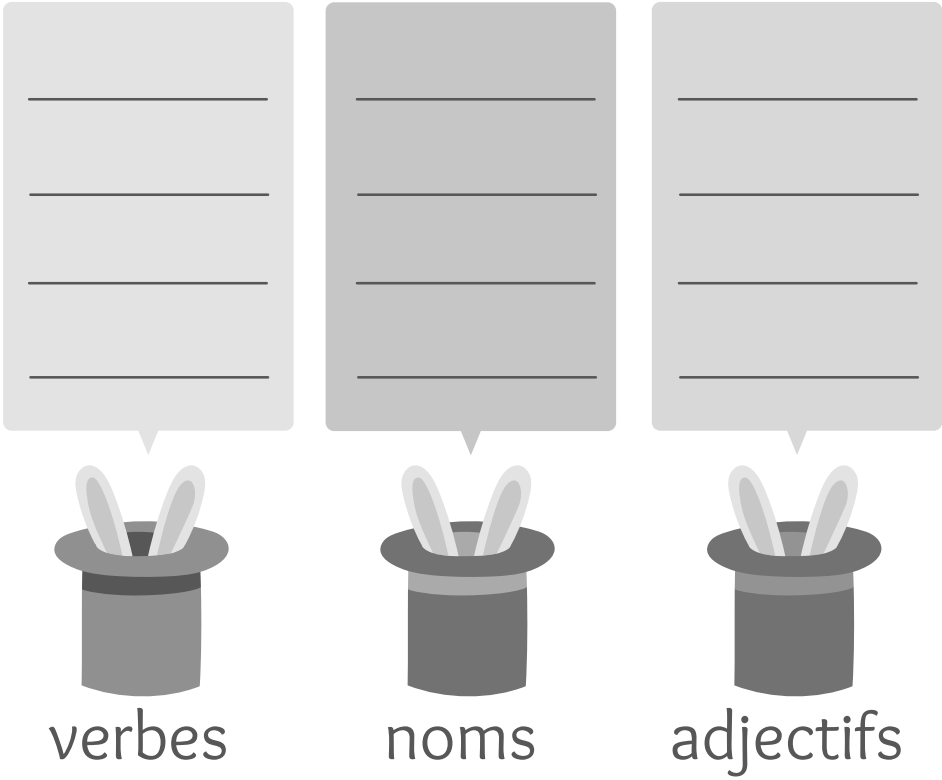

| conduire | chat | bouteille | football |
|---|---|---|---|
| livre | gentil | écrire | énorme |
| jouer | brillant | joli | forêt |

# Complète la suite numérique.

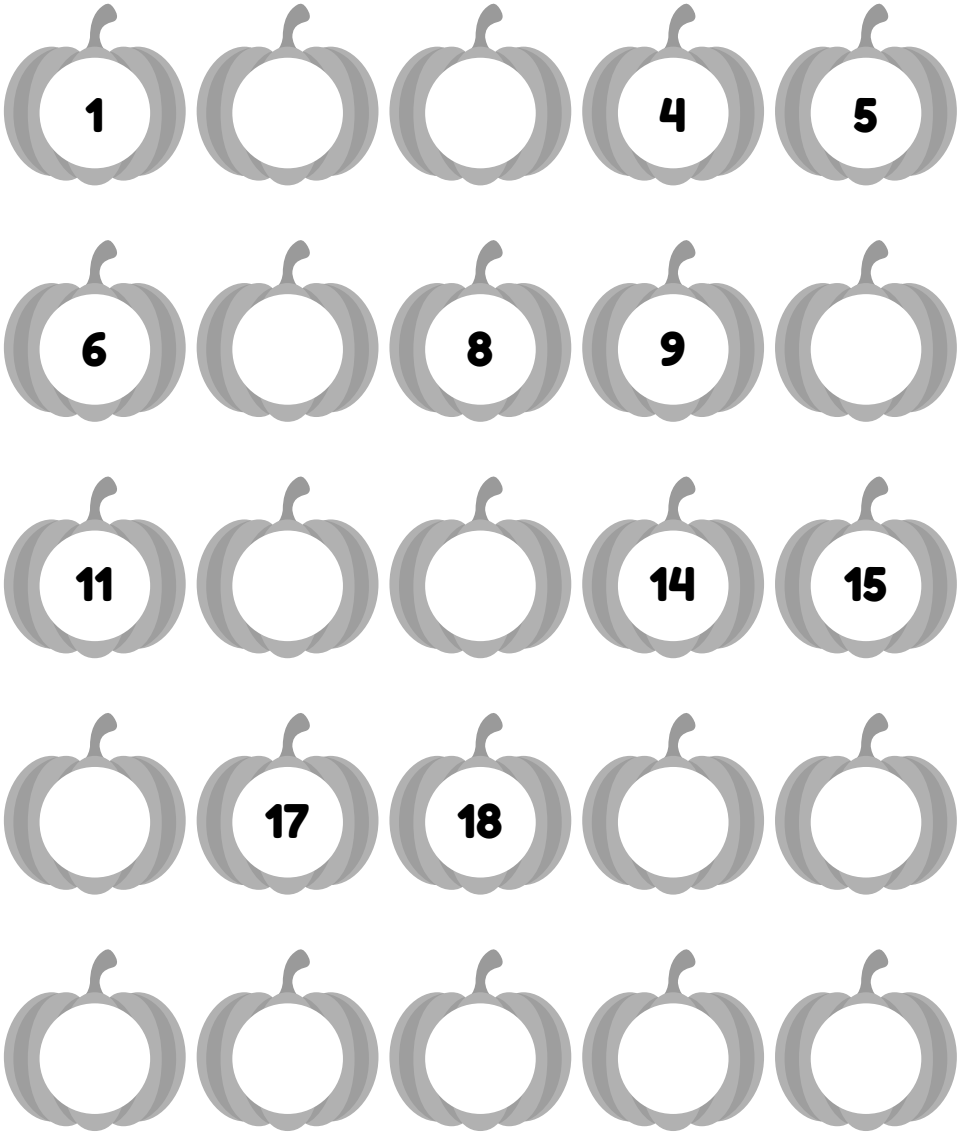




# Entoure le bon nombre d'éléments..

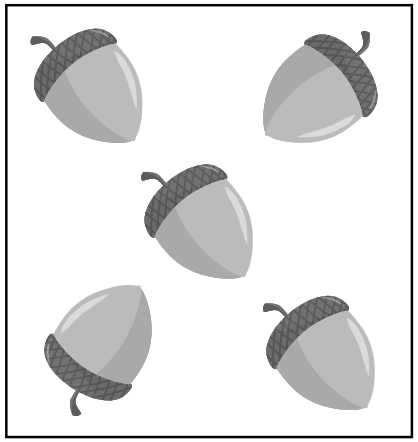

4 5 6 7

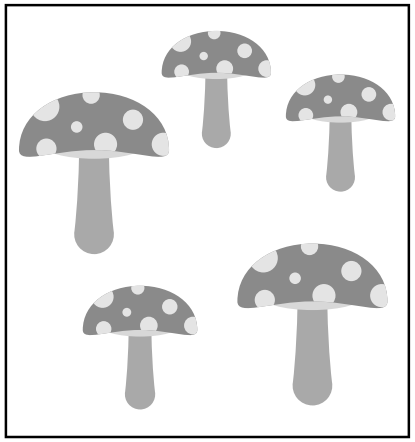

7 6 5 4

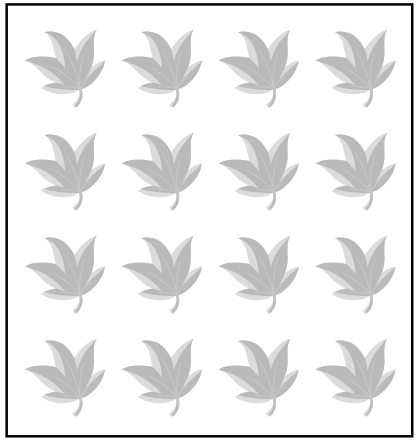

18 16 14 12

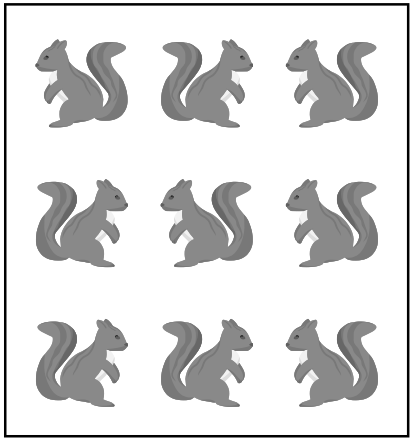

12 9 6 10

# Dénombre les éléments.

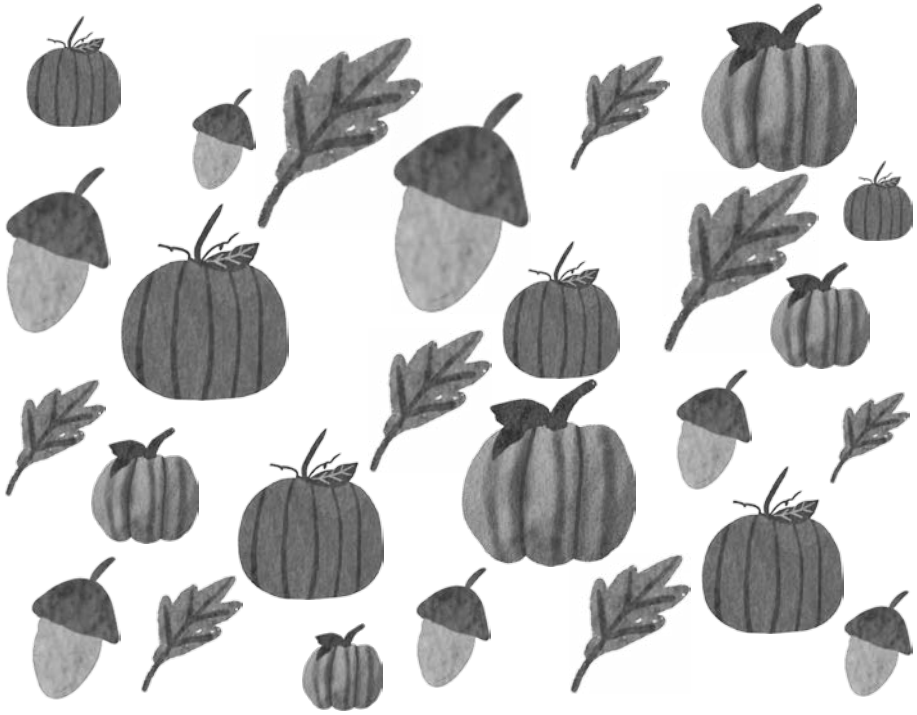

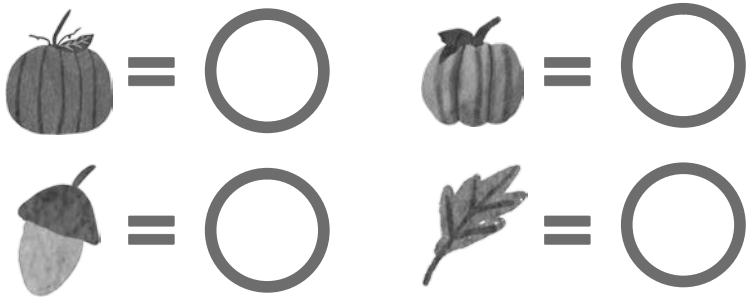



# Complète les suites.

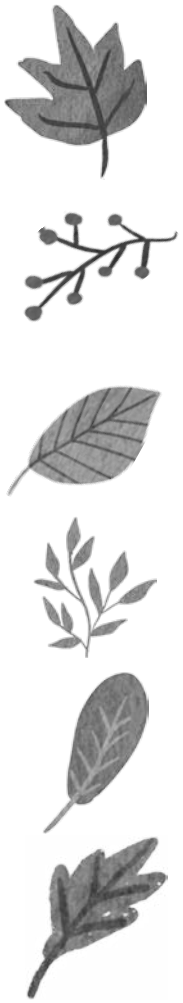

| | | | | | |
|---|---|---|---|---|---|
| 59 | 58 | | | 55 | |
| 3 | 6 | | | | 18 |
| 2 | 4 | | 8 | | |
| 70 | | 80 | 85 | | |
| 90 | | 88 | | | 85 |
| 10 | 20 | | | 50 | |

# Coloriage.

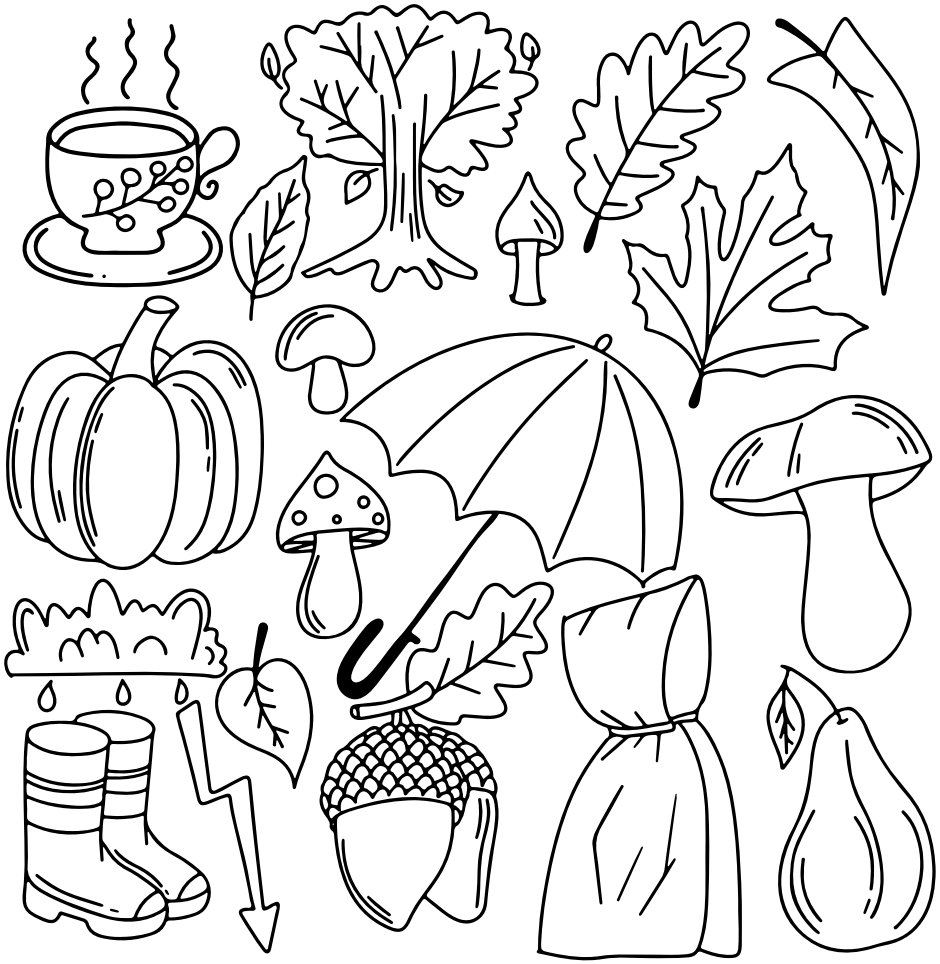



# Trouve la sortie en comptant 2 par 2.

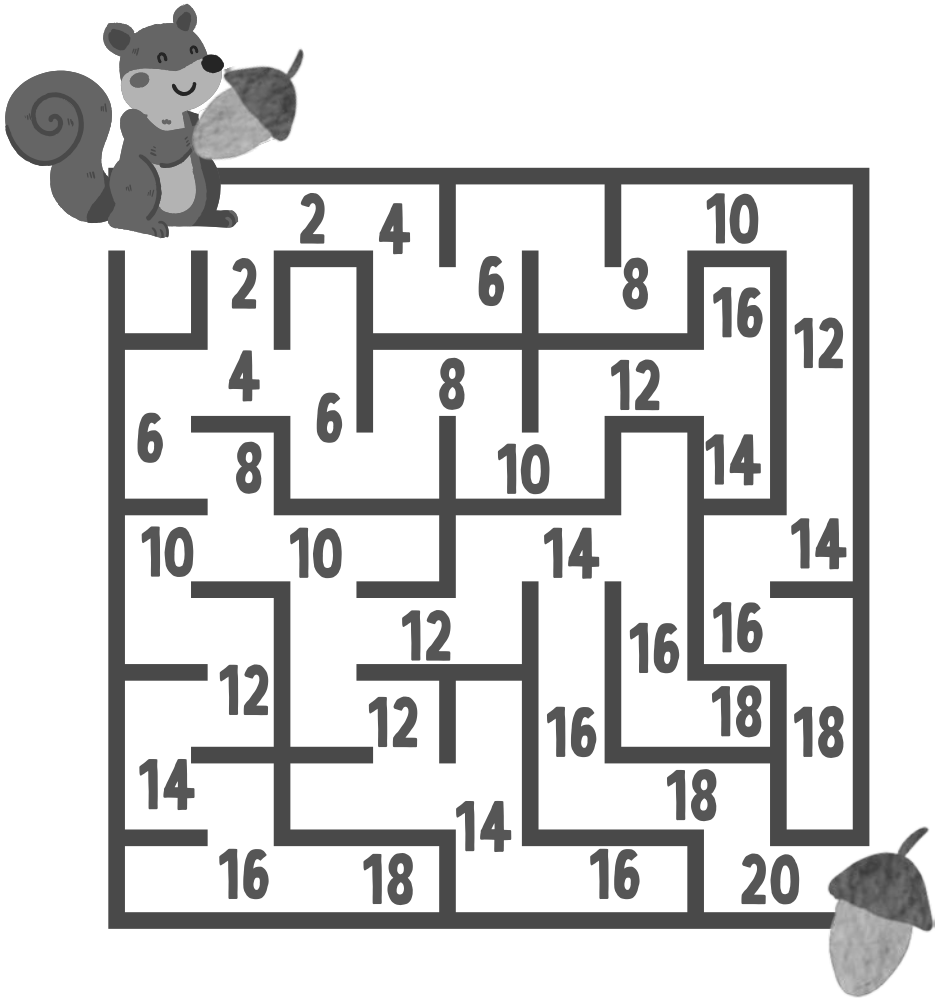

# Coloriage.

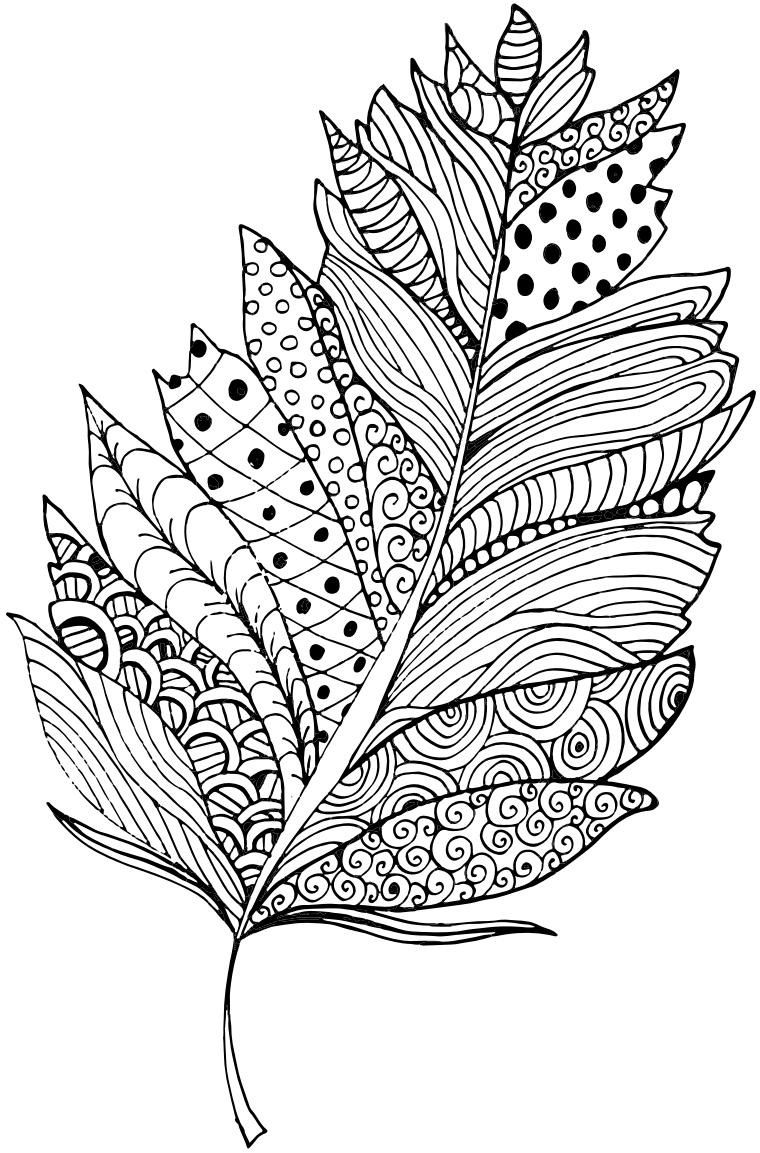



# Dénombre et reponds à la question.

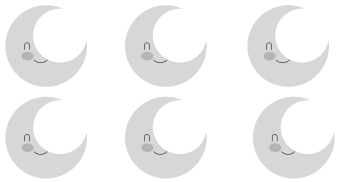

Combien ? _____

Pair ou impair ? _____

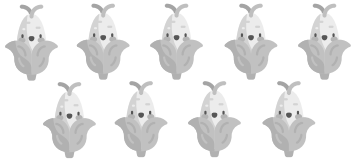

Combien ? _____

Pair ou impair ? _____

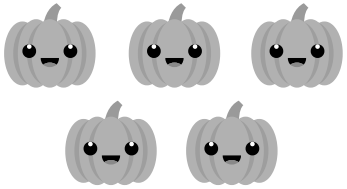

Combien ? _____

Pair ou impair ? _____

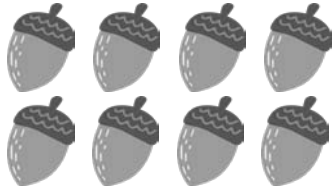

Combien ? _____

Pair ou impair ? _____

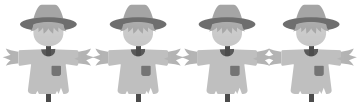

Combien ? _____

Pair ou impair ? _____

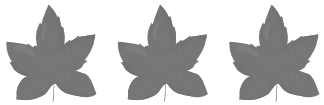

Combien ? _____

Pair ou impair ? _____

# Coloriage.

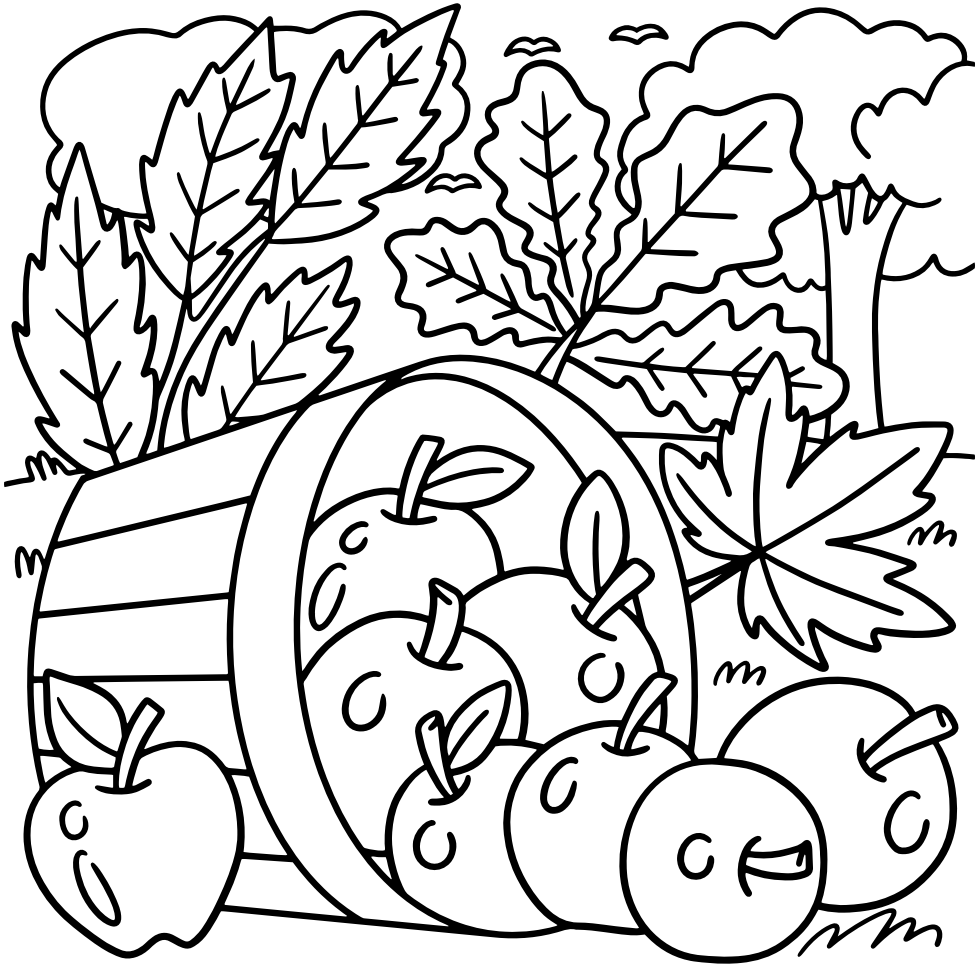



# Effectue les calculs en dessinant les points.

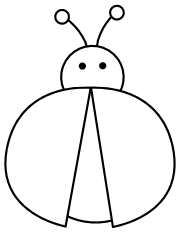

5+4=

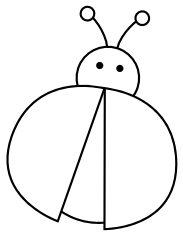

2+7=

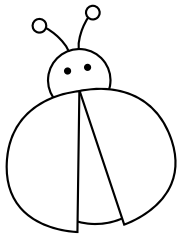

9−3=

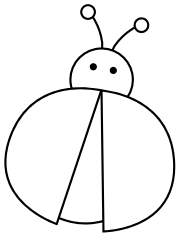

6−2=

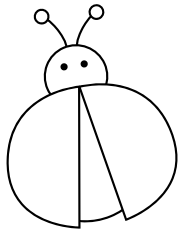

8+3=

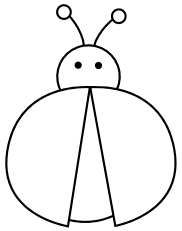

7+5=

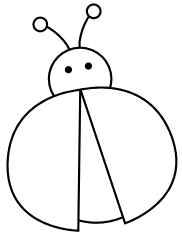

6−5=

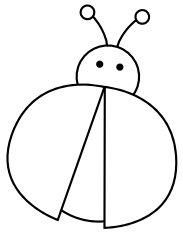

7−4=

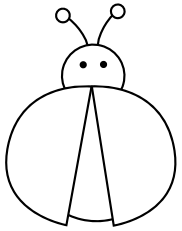

10+2=

# Retrace les lettres et complète l'alphabet.

A B C D E F G

H I J K L M N

O P Q R S T

U V W X Y Z



# Coloriage.

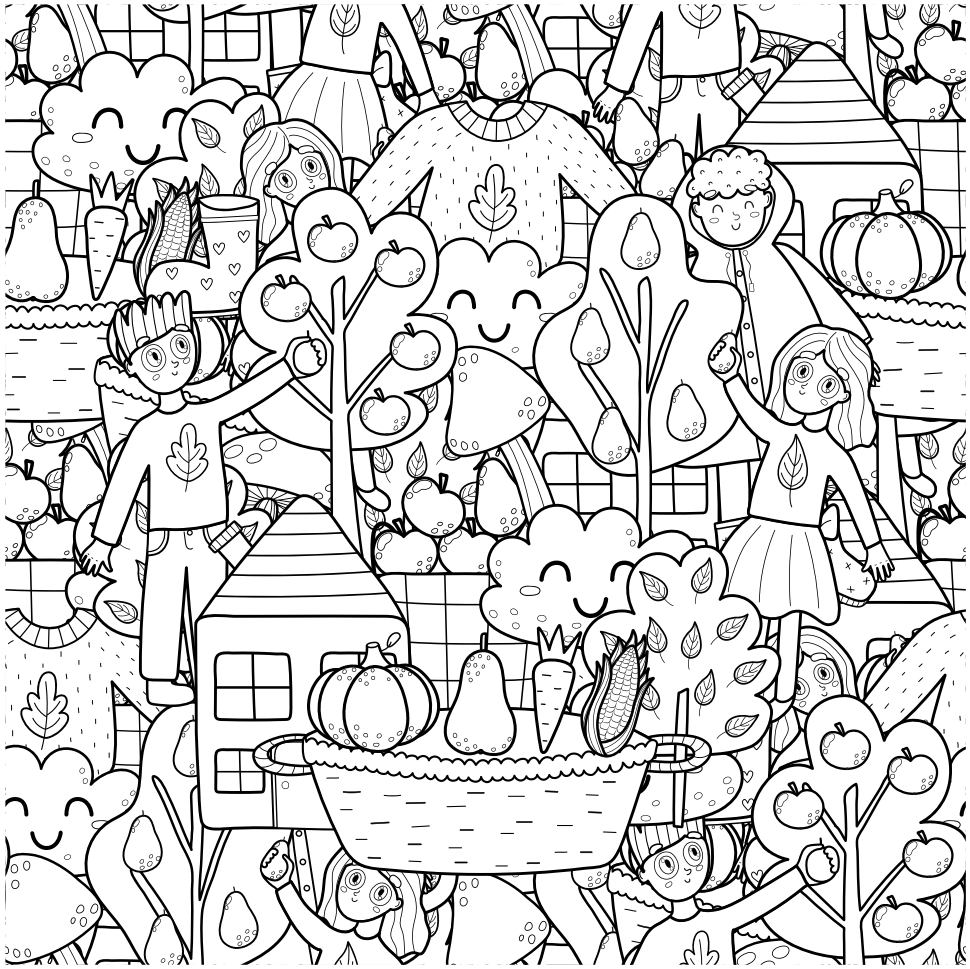

# Trouve 6 différences.

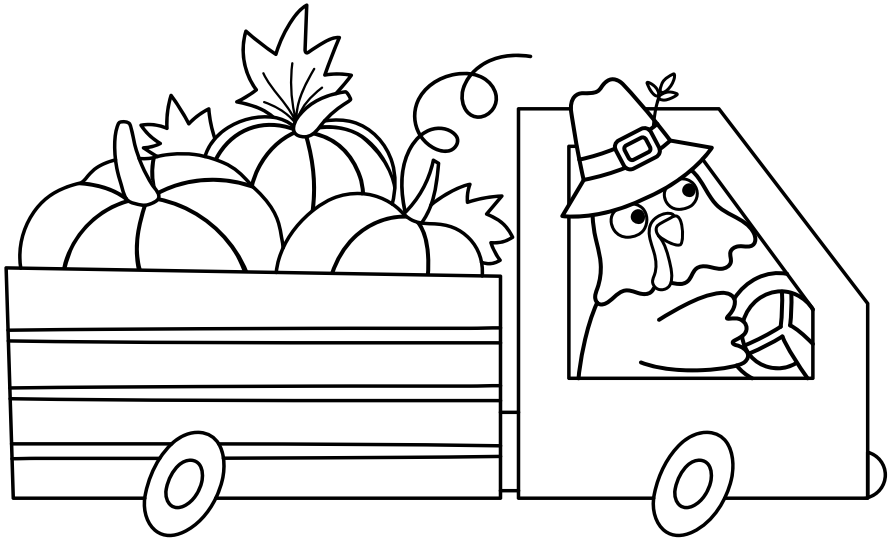

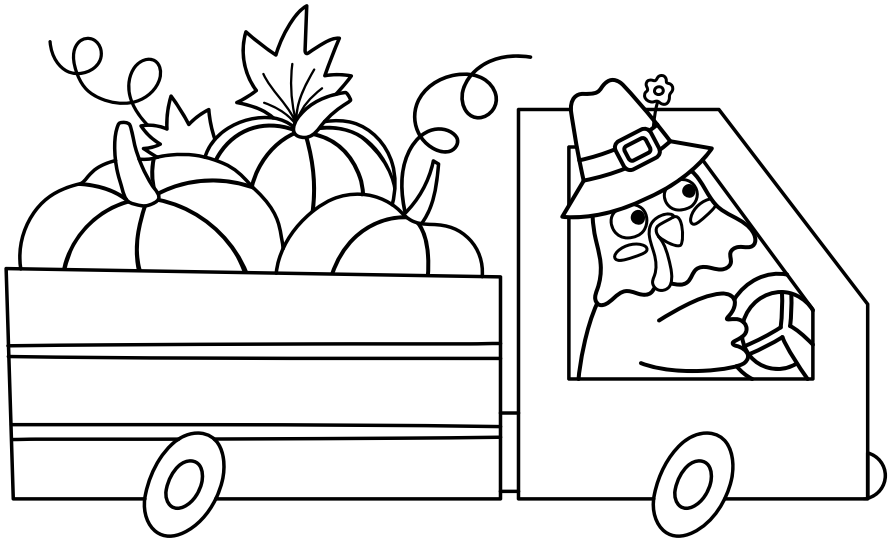



# Reproduis les images.

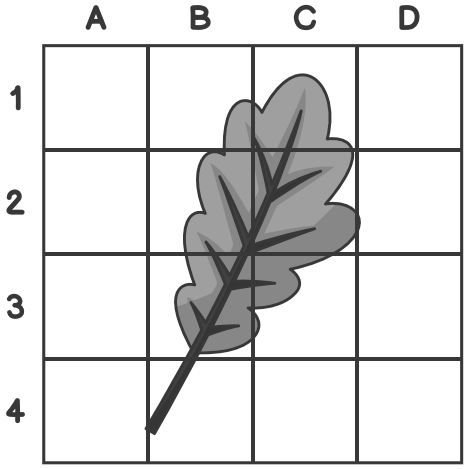


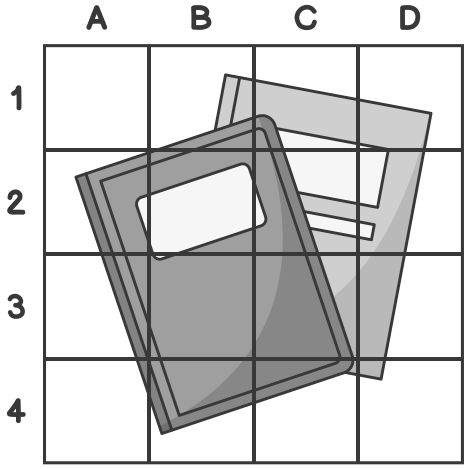


| | A | B | C | D |
|---|---|---|---|---|
| 1 | | | | |
| 2 | | | | |
| 3 | | | | |
| 4 | | | | |

| | A | B | C | D |
|---|---|---|---|---|
| 1 | | | | |
| 2 | | | | |
| 3 | | | | |
| 4 | | | | |

# Effectue les soustractions.

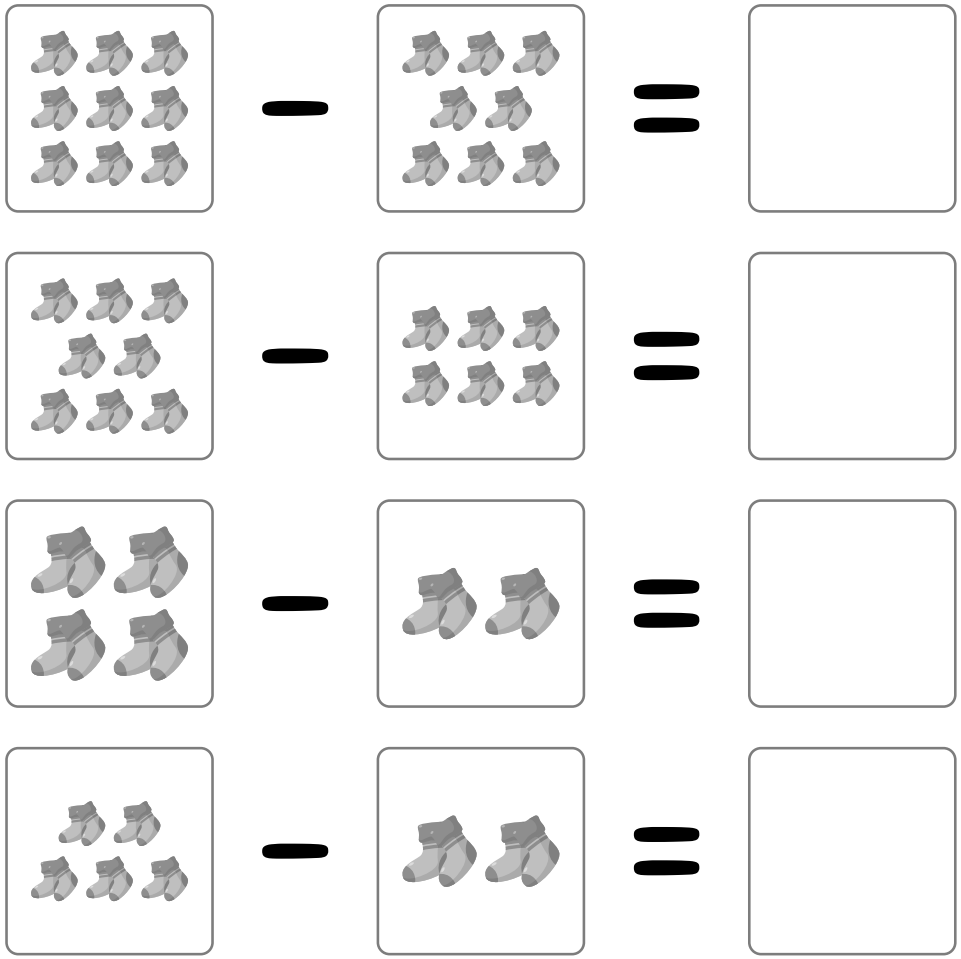



# Coloriage

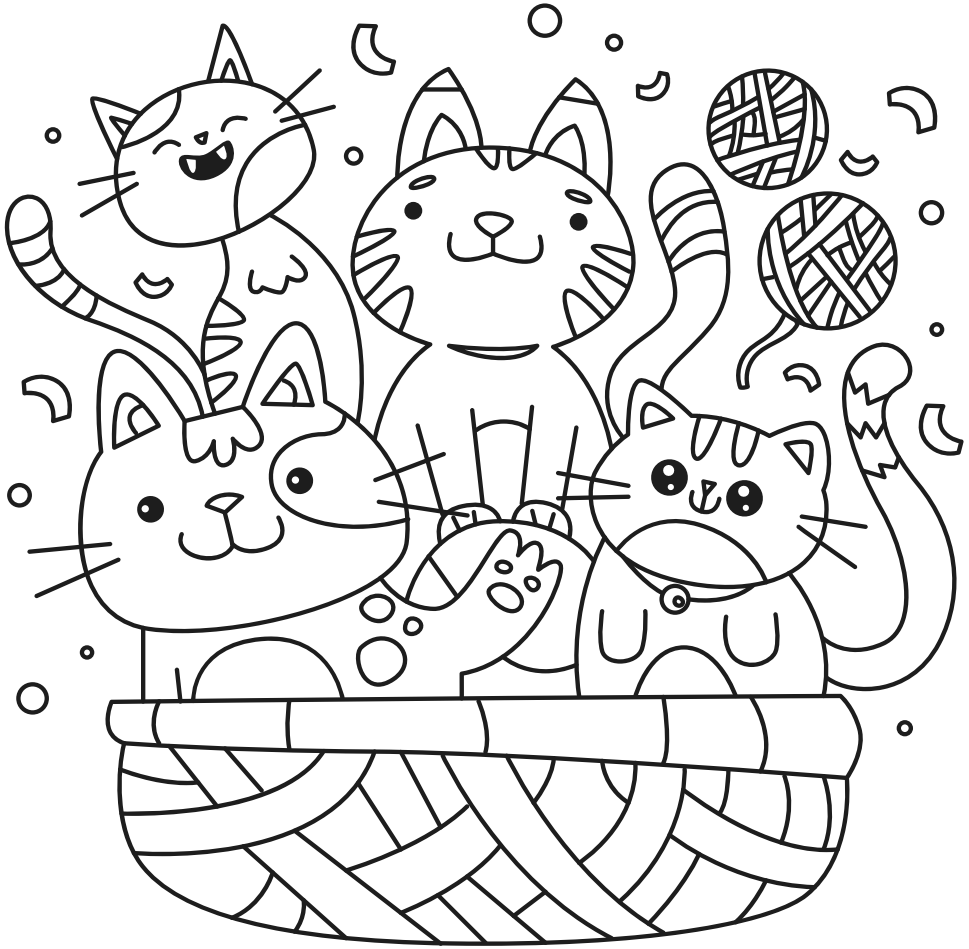

# Effectue les additions.

| | | |
|---|---|---|
| 5 + 2 = ☐ | 1 + 7 = ☐ | 2 + 7 = ☐ |
| 0 + 3 = ☐ | 6 + 3 = ☐ | 3 + 5 = ☐ |
| 1 + 9 = ☐ | 5 + 5 = ☐ | 3 + 7 = ☐ |
| 0 + 2 = ☐ | 5 + 1 = ☐ | 2 + 6 = ☐ |
| 6 + 4 = ☐ | 2 + 4 = ☐ | 3 + 3 = ☐ |
| 7 + 0 = ☐ | 8 + 2 = ☐ | 4 + 4 = ☐ |



# Écris les mots.

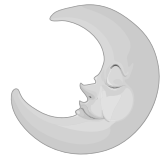

E L N U

_ _ _ _ _ _ _ _ _

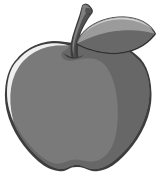

E T T O M A

_ _ _ _ _ _ _ _ _

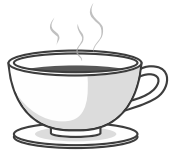

A É C F

_ _ _ _ _ _ _ _ _

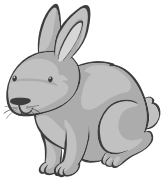

I L A N P

_ _ _ _ _ _ _ _ _

# Dénombre les éléments.

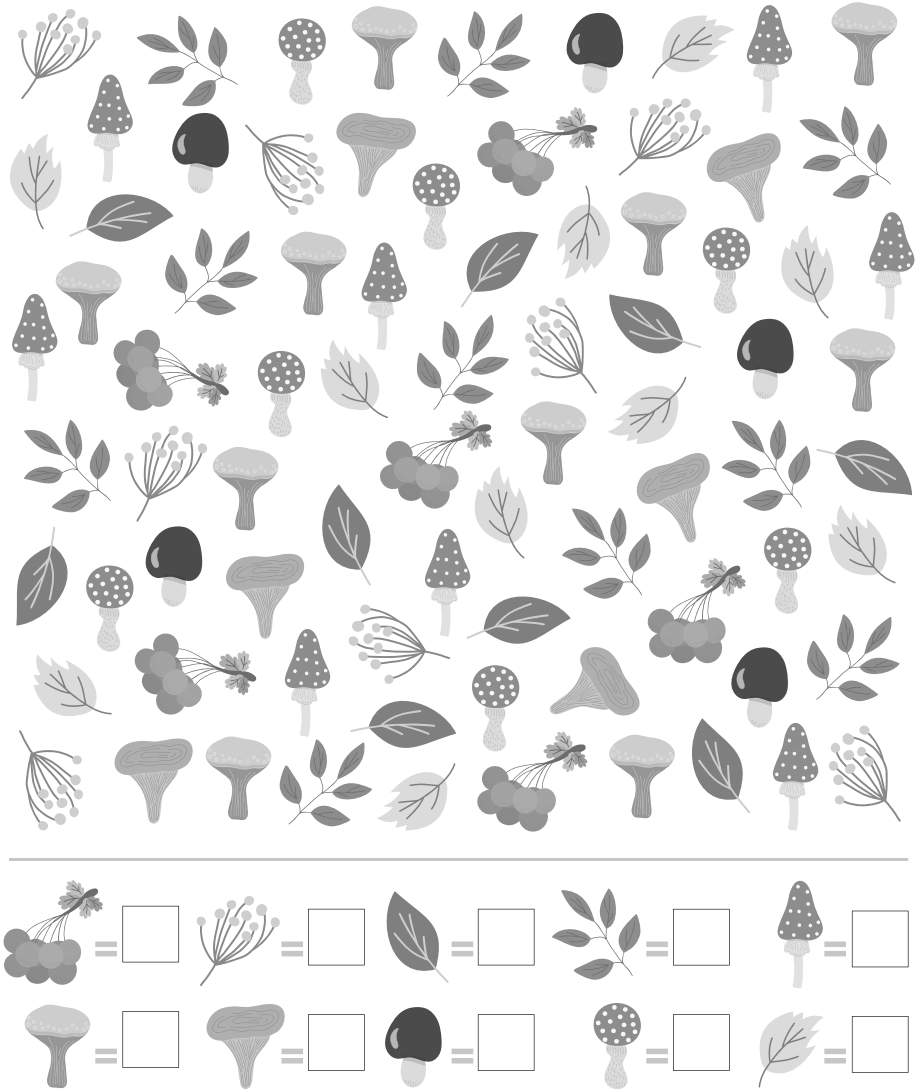



# Compare les quantités.

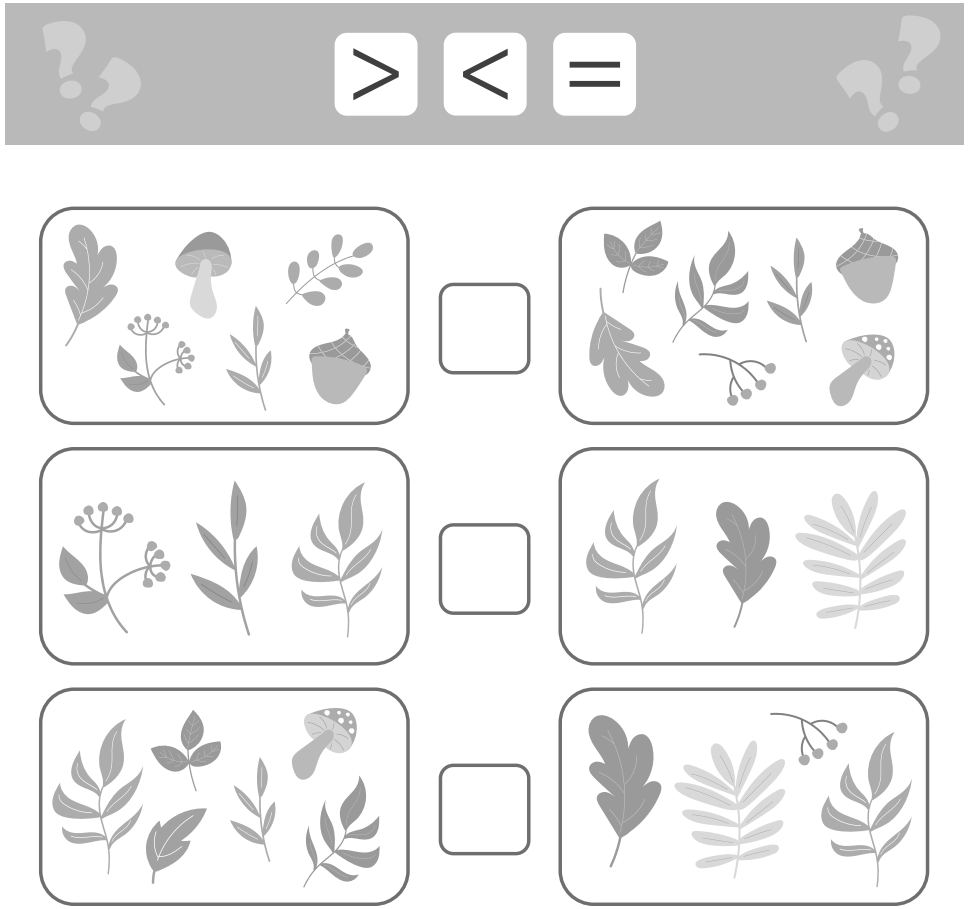

# Coloriage.

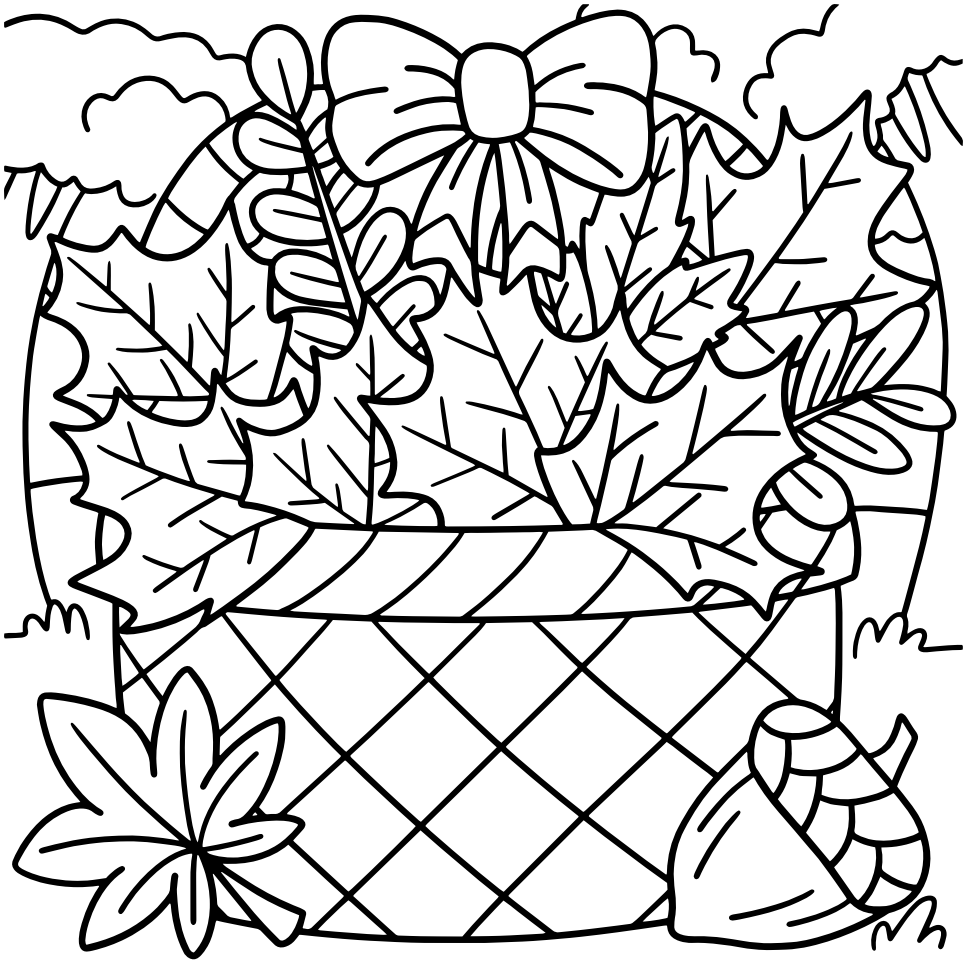



# Relie les points.

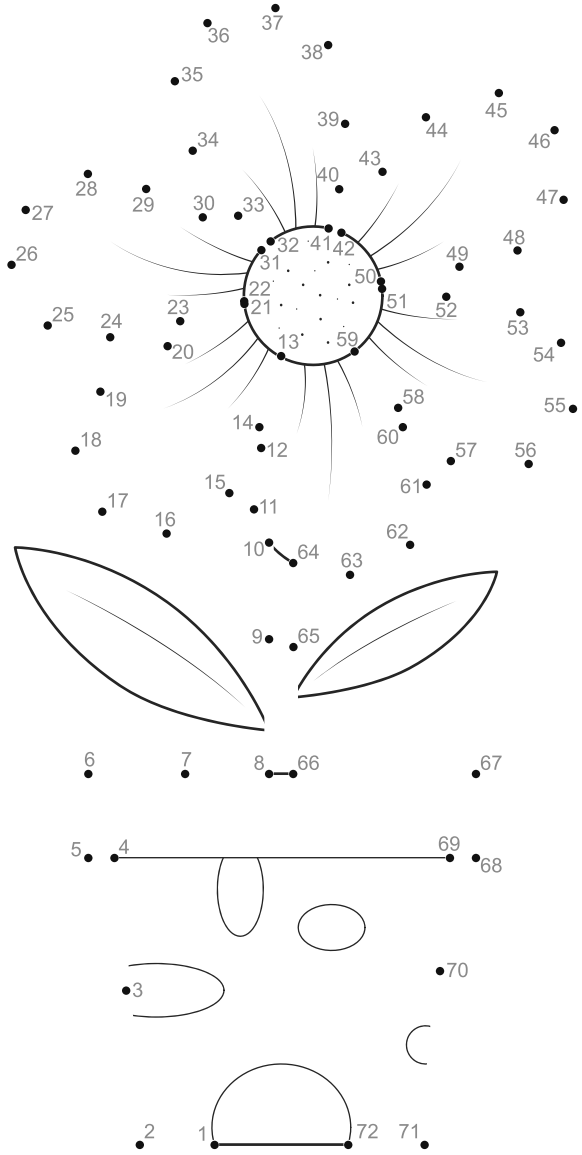

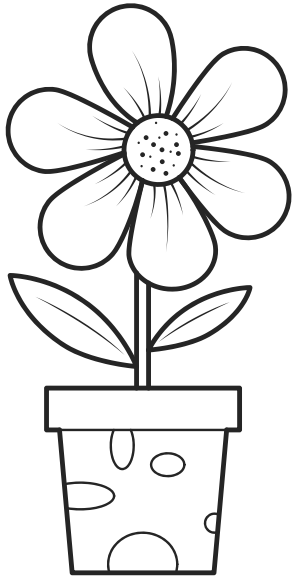

# Coloriage.

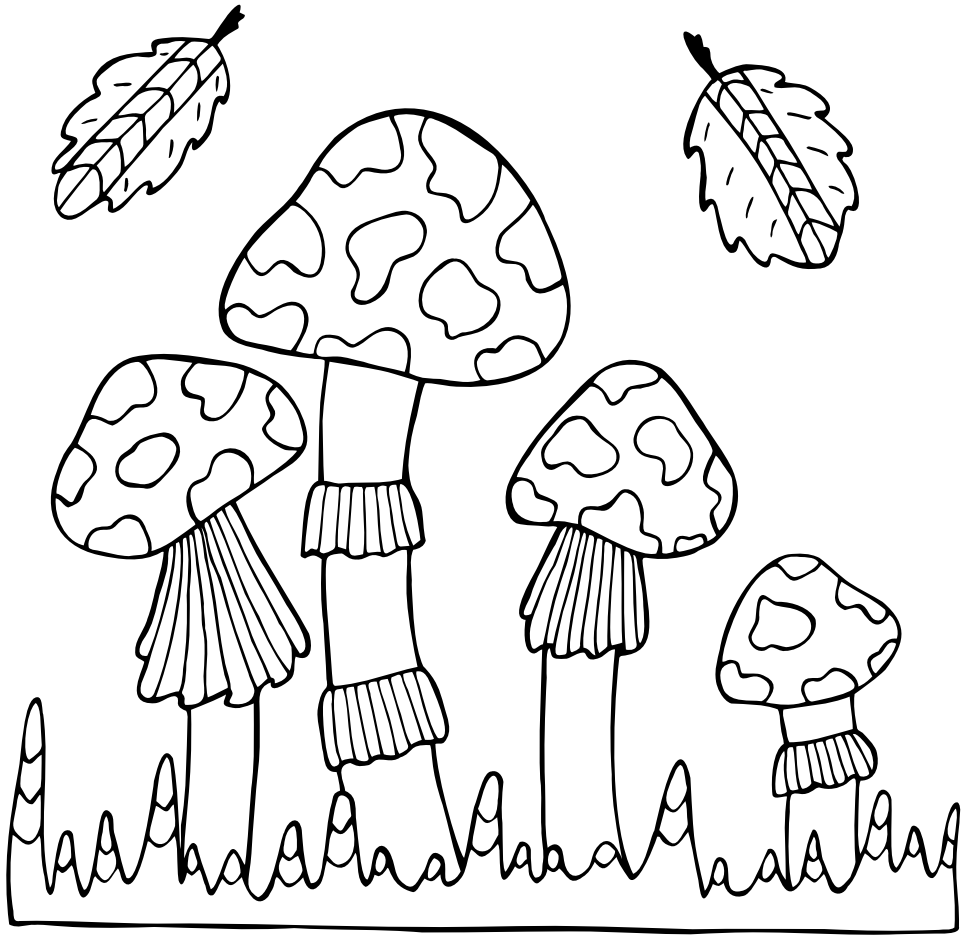



# Coloriage.

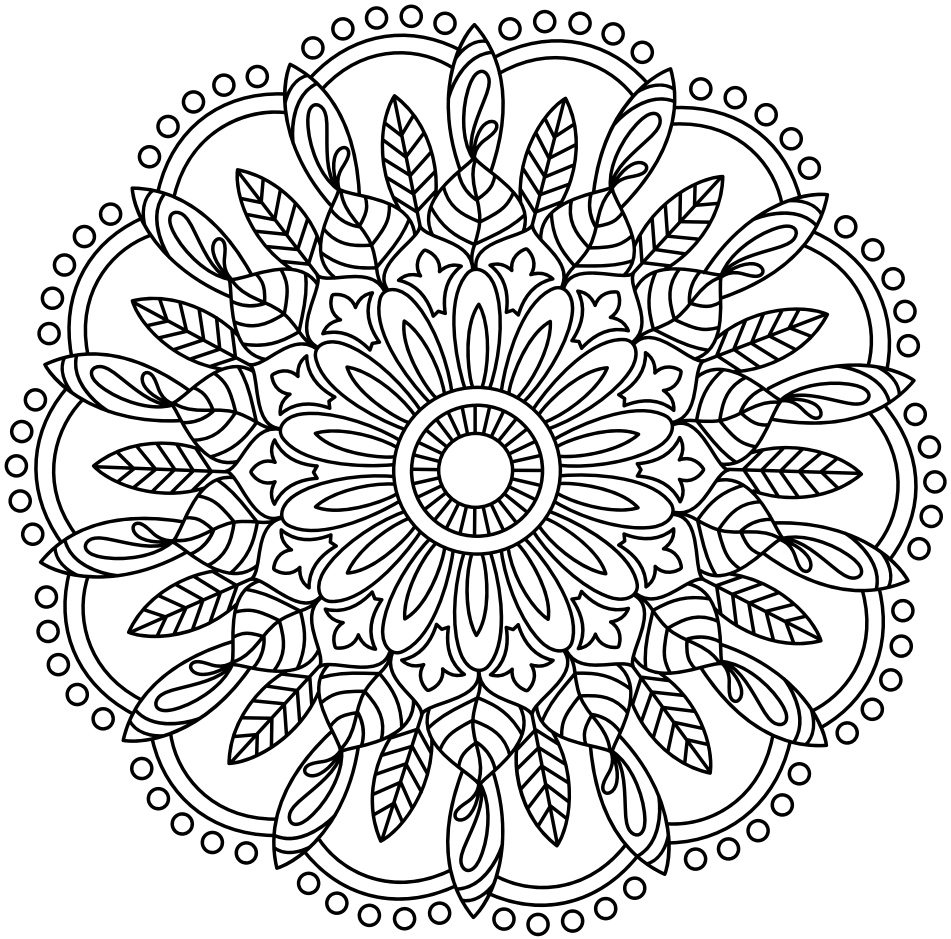

www.laety.me